ARMY PUBLIC SCHOOL

DANAPUR CANTT

ACADEMIC SESSION: 2024-25

HOLIDAY HOMEWORK

NAME:

CLASS:

ROLL NO:

SUBJECT: ENGLISH

I. Read the passage given and answer the questions given below:

Lord Rama has two names, Shri Ram and Shri Ramchandra. It's believed that Lord Rama was born in Treta Yuga. His wife's name was Sita.

Lord Rama loved his wife very much. He was very intelligent and courageous. He had three other brothers named Lakshmana, Bharata, and Shatrughna.

Once he went into exile and returned to his homeland after 14 years. When he returned, people lit the lamps of ghee and celebrated Diwali on that day.

The forest where Lord Rama had spent 14 years of his life was named Dandakaranya.

Questions –

1. What were the names of Lord Rama's brothers?

Ans: _____

2. How many years did Lord Rama spend in the forest?

Ans:_____

3. What did people do when Lord Rama

returned to his homeland?

Ans:_____

_____

4. Make sentences:

a) believed- _____

b) exile - _____

5. Find out any two adjectives from the passage and write them:

Ans: _____

6. WRITINGS

a.

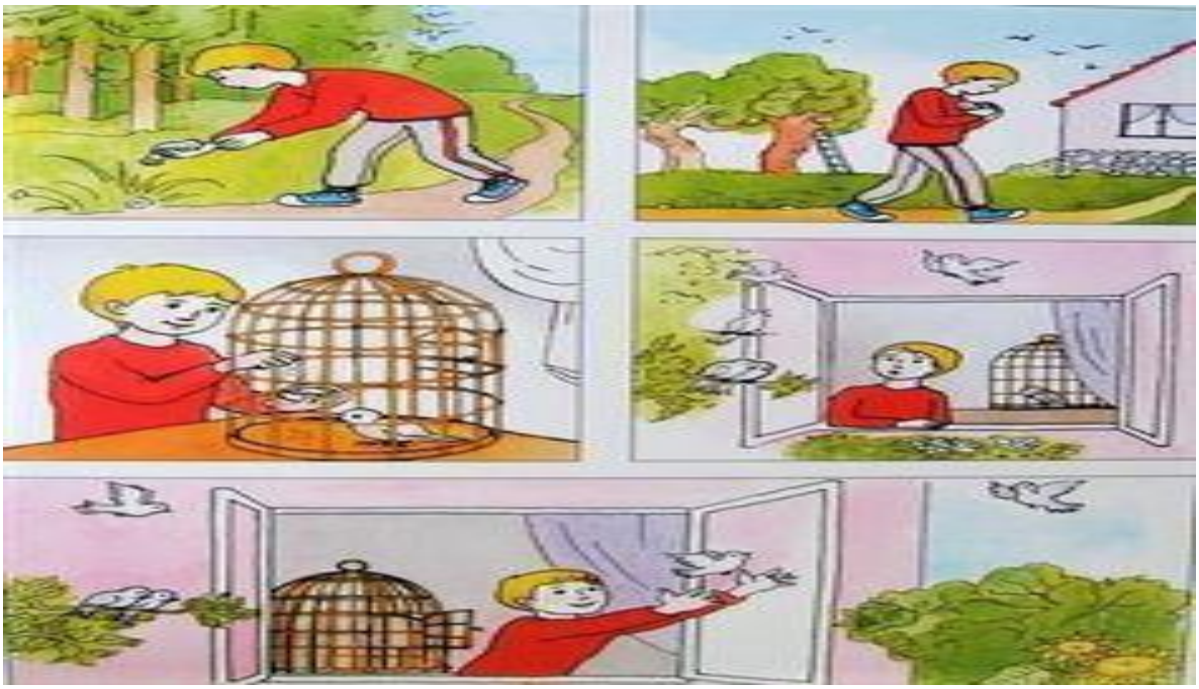

Sequence story writing:

Look at pictures given below, follow the sequence of events and frame a story in 8-10 lines only. Also give a suitable title to it.

_____

_____
_____
_____
_____
_____
_____
_____
_____

7. GRAMMAR:

A) Underline the common nouns and circle the proper nouns in the following sentences:

1. Gauri is my best friend.
2. I go to school with my friend Rohan.
3. We are going to the park.
4. She has six dogs.
6. Mummy works hard to give us what we want.
7. Raju has a little sister.
8. I send the parcel yesterday.
9. The Ganges is a holy river.
10. We are going to Turkey in summer.

B) Underline the collective nouns in the following sentences:

1. Pulling with all their might, a herd of oxen hauled rocks.
2. Schools of fish swam quickly up the cool mountain stream.
3. Herds of elephants ate the trees bare.
4. Colonies of beavers built the dams to hold back the flowing water.
5. Packs of wolves ran through the pine forest.
6. Hive of bees gathered sweet nectar.

C) Fill in the blank with the correct plural form of given words in the brackets.

1. She has eaten two __(chocolate).
2. (Child) __are jumping.
3. There were Five (lion)____in the forest.
4. There are four (knife) ____in the kitchen.
5. They bought three (Pencil) ____.
6. Mohan bought (tomato)____, (potato)____, and (onion).
7. Suman saw two (man) ___in the park.
8. Hen gives three (egg) ____.
9. Heena likes the Pink colour of (dress) ___.
10. She drinks two (glass) ____ of milk daily.

D) Choose the correct abstract noun to complete the sentence.

1. My (friendship/friend) with Reena goes back many years.
2. It takes (patience/patient) to learn painting.
3. The house was in complete (dark/ darkness).
4. It was a (pleasure/please) to meet all my friends.

IV) PROJECT WORK

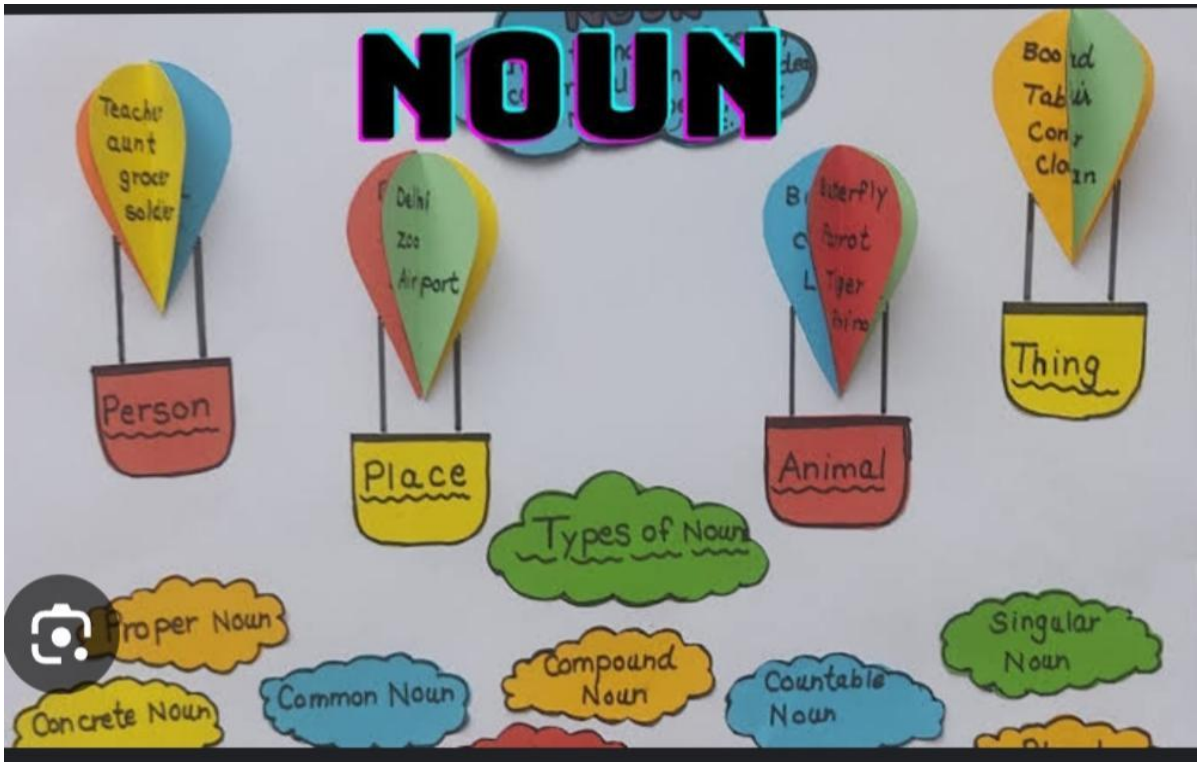

Prepare a project on nouns. (any one)

Few pictures are also given for reference.

NOUN
Teacher
aunt
grocer
soldier
Person
Delhi
zoo
Airport
Place
Butterfly
Parrot
Tiger
Animal
Board
Table
Chair
Clothes
Thing
Types of Nouns
Proper Noun
Concrete Noun
Common Noun
Compound Noun
Countable Noun
Singular Noun

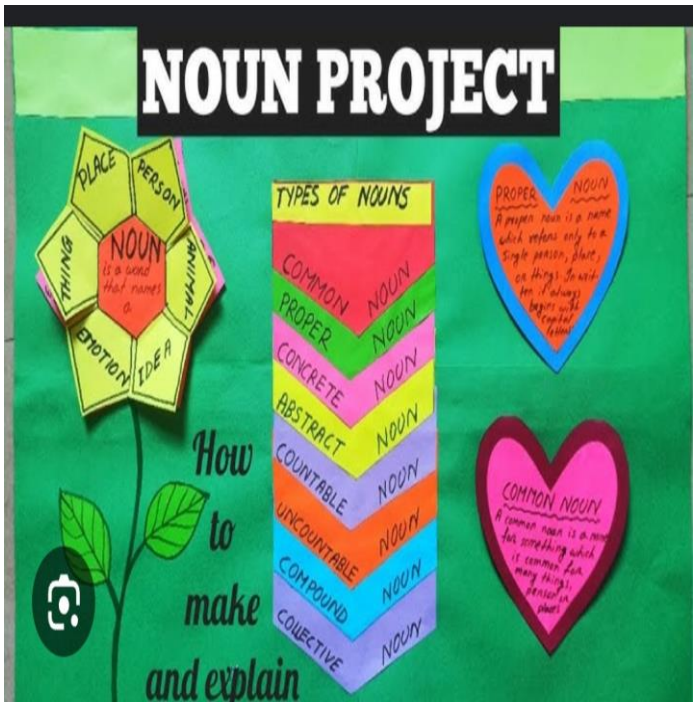
NOUN PROJECT
PLACE
PERSON
THING
ANIMAL
EMOTION
IDEA
NOUN
is a word that names a
TYPES OF NOUNS
COMMON NOUN
PROPER NOUN
CONCRETE NOUN
ABSTRACT NOUN
COUNTABLE NOUN
UNCOUNTABLE NOUN
COMPOUND NOUN
COLLECTIVE NOUN
PROPER NOUN
A proper noun is a name which refers only to a single person, place, or thing. It will be for (always) begins with a capital letter.
COMMON NOUN
A common noun is a name for something which is common for many things, persons or places.
How to make and explain

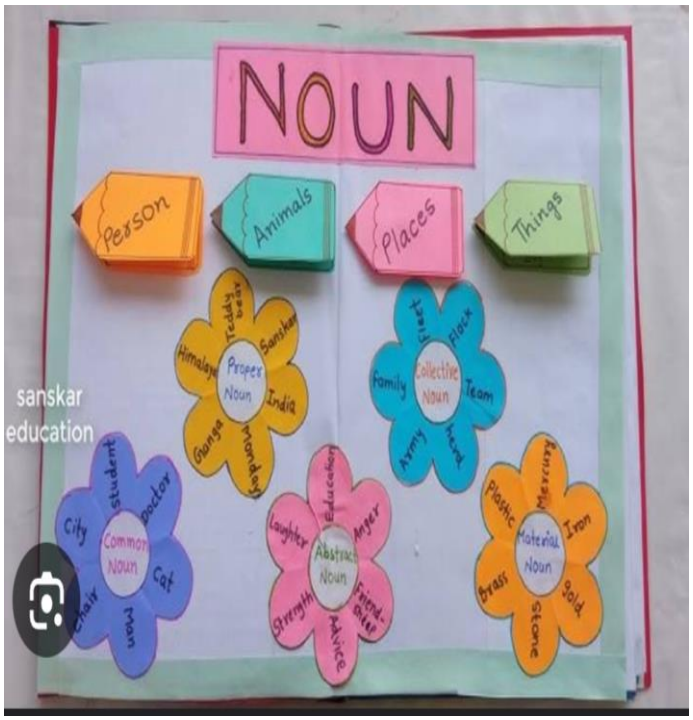
NOUN
Person
Animals
Places
Things
Teddy bear
Sanskar
Himalaya
Proper Noun
India
Gunga
Monday
Flock
Herd
Family
Collective Noun
Team
Army
Student
Doctor
City
Common Noun
Cat
Chair
Mom
Education
Anger
Laughter
Abstract Noun
Friendship
Strength
Advice
Mercury
Iron
Plastic
Material Noun
Gold
Brass
Stone
sanskar education

विषय: हिंदी

1. स्वामी विवेकानंद से संबंधित **20** पंक्तियों को लिखें तथा याद करें|

2. भारत में मनाए जाने वाले त्योहारों के चित्रों का एक कोलाज बनाओ |

3. विभिन्न प्रकार के योगासन का चित्र चिपकाएँ और उनके नाम लिखें|

4. अपने लेखन को बेहतर बनाने के लिए सुलेख लिखें |

5. किन्हीं **15** मुहावरे लिखकर उनके अर्थ लिखें तथा उनसे वाक्य बनाएँ|

6. पढ़ाए गए सभी पाठ की पुनरावृत्ति करें|

SUBJECT: MATHS

1. Learn table up to 20
2. Write 7 basic symbols of Roman numbers on one A4 sheet and Roman numerals from 1 to 100 also on A4 sheet (each A4 sheet contains only 10 Roman numerals.)
3. Make an Indian place value chart up to lakhs on big-size chart paper.
4. Make an international place value chart up to a hundred thousand on big-size chart paper.
5. Make a portrait of two Indian mathematicians and also write their contribution in the field of mathematics.
6. Practice all the taught exercises.

SUBJECT: EVS

Q1. Fill in the blanks.

a. Our fathers parents and their sibling are our _____ parents.
b. _____ is an exceptional mammal which lays eggs.
c. The characters that pass from one generation to other are known as _____ characters.
d. Our body is made up of millions of tiny structures called _____ .
e. _____ bring about movement by contracting and relaxing.
f. The largest muscle in our body is _____ , running from the buttock to back of the thigh.
g. Our heart beats _____ times in a minute.
h. An adult has about _____ litres of blood in his body.
i. The process by which living organisms produce babies is called _____ .
j. _____ system is also known as the master system of the body.
k. The colour of our skin is due to the presence of a pigment called _____ .
l. Lame or handicapped people use limbs _____ to move around.

Q2. Define the following terms.

a) Adoption.

_____

_____

b) fostering

_____

_____

c) heredity

_____

_____

d) mammals.

_____

_____

e) respiration.

_____

_____

_____

f) reproduction

_____

_____

g) excretion

_____

_____

h) sense organs.

_____

_____

i) people with special needs

_____

_____

Q3. Draw well-labeled diagram of the following on an A4 sheet.

a. Digestive system
b. Respiratory system
c. Excretory system

Q4.

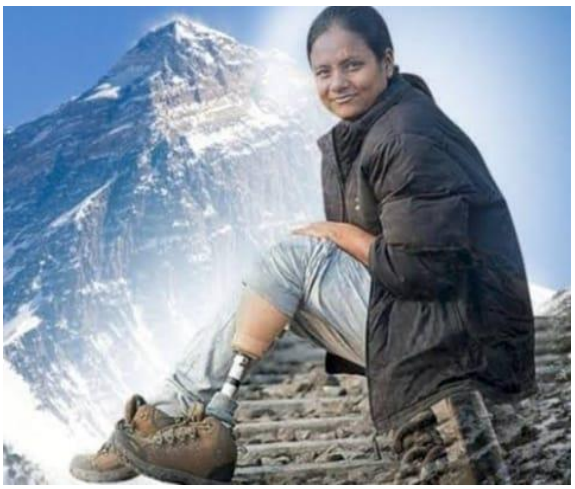

Following are the pictures of some differently-abled people. Paste their pictures on an A4 sheet of paper and write about their various achievements.

Name: _____

Special Achievement:

_____

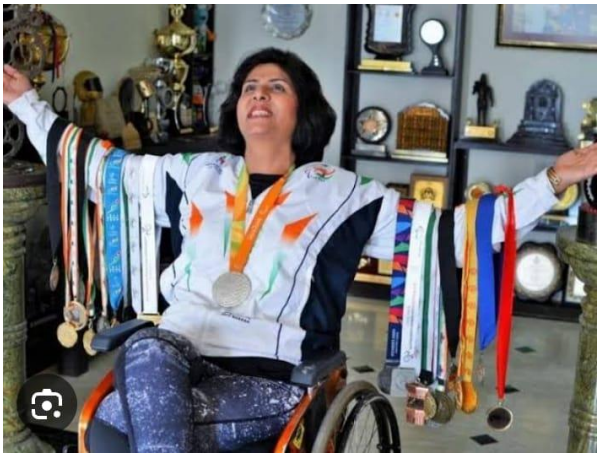

Name: _____

Special Achievement:

_____

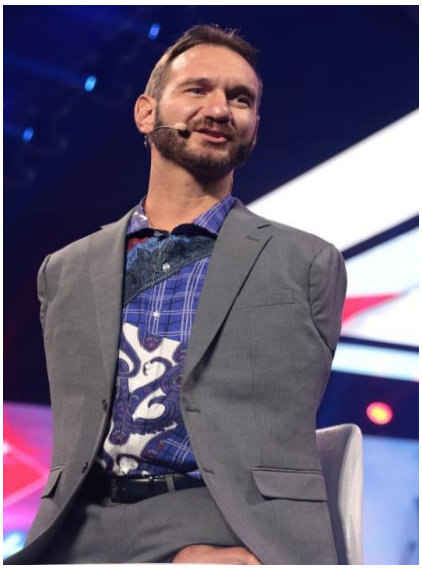

Name: _____

Special Achievement:_____

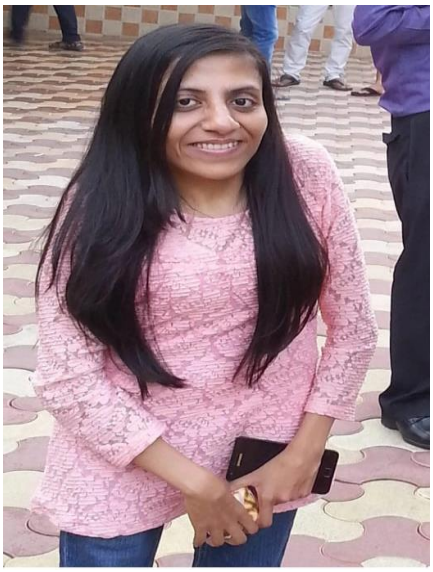

Name:_____

Special Achievement:_____

SUBJECT: COMPUTER

1. Fill in the blanks.
   a) Memory of the computer is measured in _____ and _____.
   b) _____ is the process of copying data from RAM to the hard disk.
   c) _____ are used to plug in computer devices.
   d) USB stands for _____.
   e) CPU is also called _____ or _____.

2. Define the following.
   a) ROM

      _____

      _____

   b) SMPS

      _____

      _____

   c) ADAPTER CARD

      _____

      _____

3. Answer the following question.

a) Explain ports. Name different types of ports.

_____

_____

_____

_____

b) What do you mean by motherboard? Give the two other names of the motherboard.

_____

_____

_____

_____

c) What is the function of disk drive? Give examples.

_____

_____

_____

_____

d) How do we open an app that is not displayed as a tile?

_____

_____

_____

_____

e) What is the advantage of using or changing a theme?

_____

_____

_____

_____

4. Paste the images of different electronic components (at least any 5) present inside the system unit (on an A4 sheet) and write their uses as well.

SUBJECT: GENERAL KNOWLEDGE

I. **General elections are being held in India from 19th April to first June 2024 in 7 phases to elect members of the Lok Sabha. The votes should be counted and results will be declared on 4th June 2024.**

Make a report on the Lok Sabha Election,2024, under the following sub heads:

1. Total number of seats - _____
2. Top five contesting parties

   _____

   _____

   _____

   _____

   _____
3. Number of seats won by different parties

   _____

   _____

   _____

   _____
4. Winning Party - _____
5. Paste newspaper cuttings related to this news.

II. Paste pictures of any five personalities who were in news this month and write 2-3 lines about them.

1.Name- _____

Occupation -_____

Reason for which they were in news-

_____

_____

_____

2.Name- _____

Occupation -_____

Reason for which they were in news-

_____

_____

_____

3.Name- _____

Occupation -_____

Reason for which they were in news-

_____

_____

_____

4.Name- _____

Occupation -_____

Reason for which they were in news-

_____

_____

_____

5. Name- _____

Occupation -_____

Reason for which they were in news-

_____

_____

_____

NOTE:

- KINDLY TAKE OUT THE PRINTOUTS OF THE WORKSHEETS AND DO THE ANSWERS.
- DIAGRAMS AND ASSIGNMNETS TO BE DONE ON A4 SHEET OR ON CHART PAPER ACCORDINGLY.
- STUDENTS ARE REQUESTED TO SUBMIT THEIR HOLIDAY HOMEWORK OF ALL SUBJECTS IN A STICK FILE.

HAVE A GREAT HOLIDAY !!

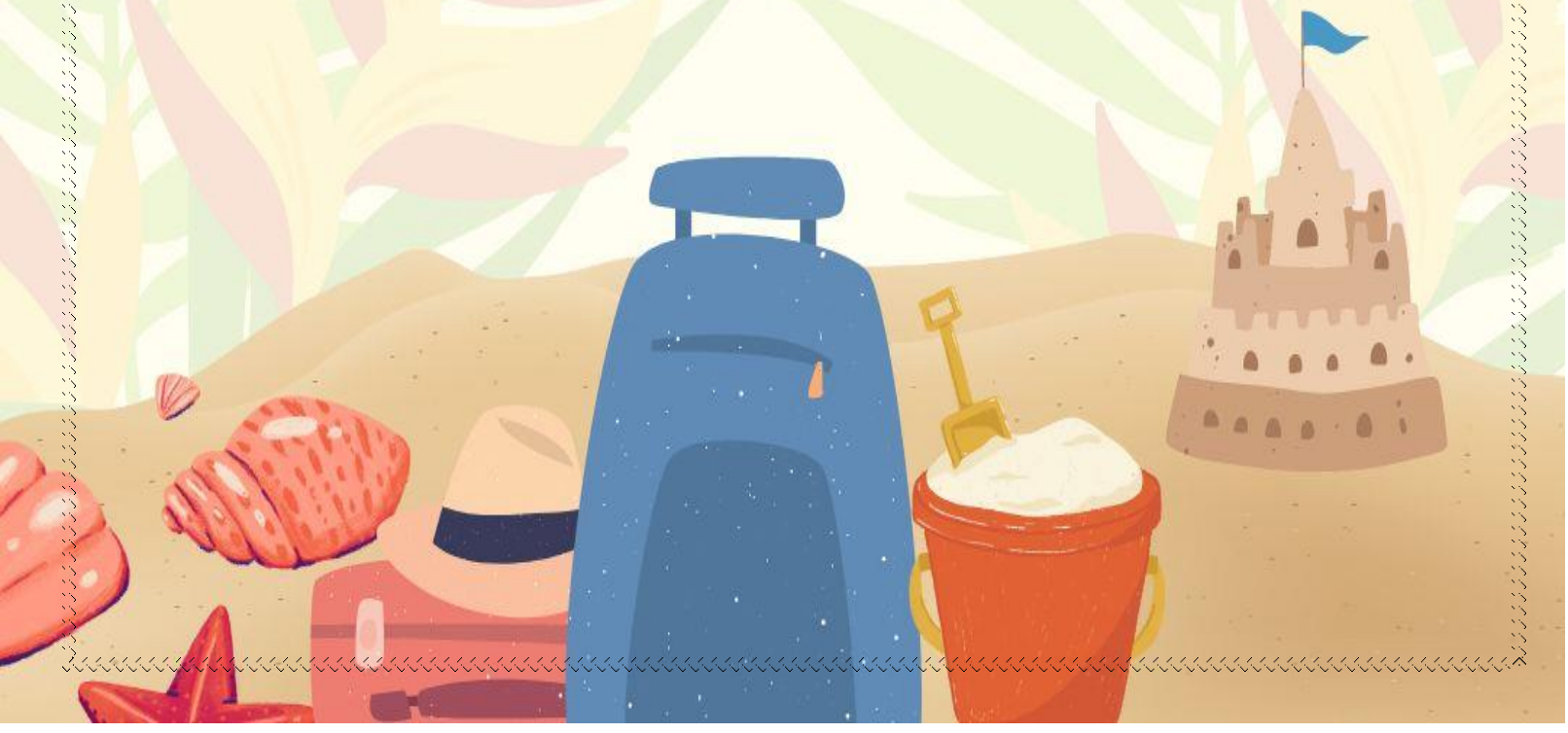